Ordering Angles

Aim: I can order angles.

Order these angles from smallest to largest. Write them in the right order in the boxes.

1. a)

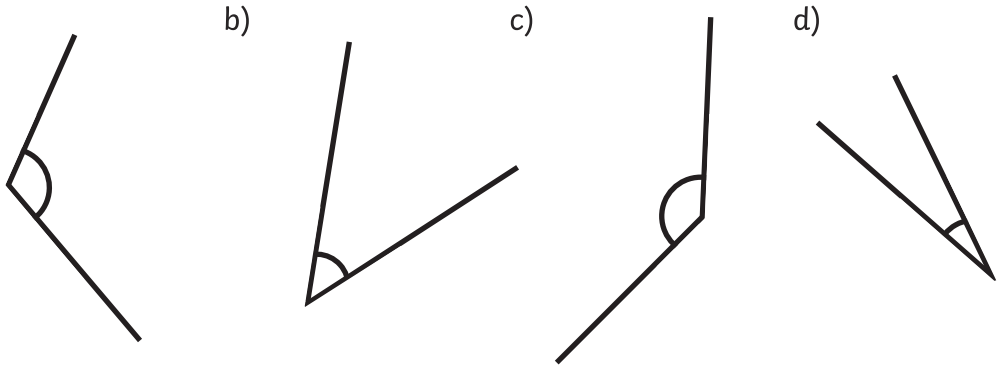

b) c) d)

2. a)

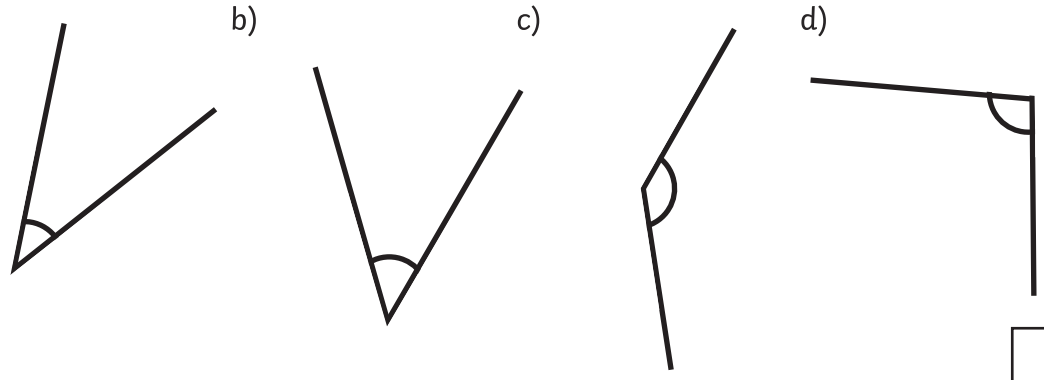

b) c) d)

3. a)

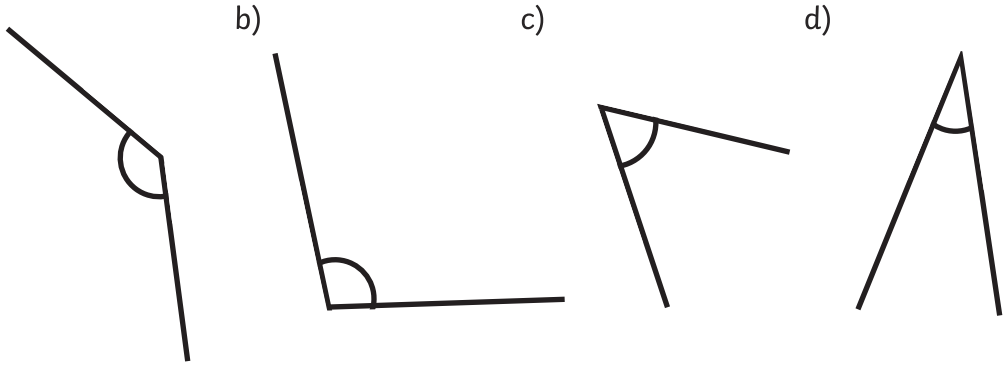

b) c) d)

4. a)

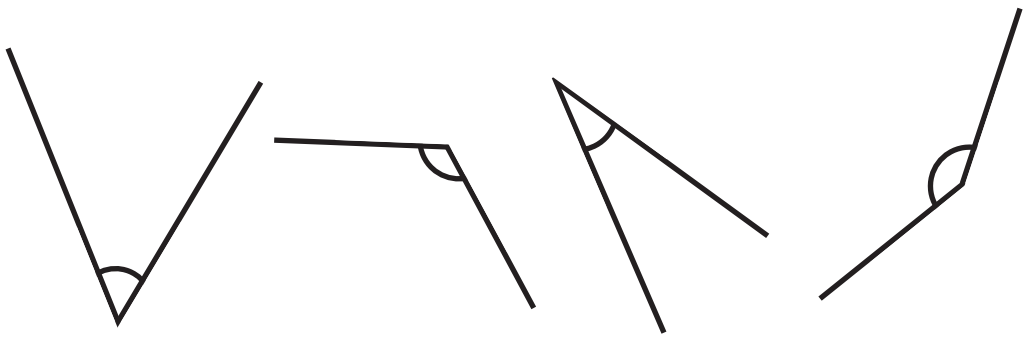

b) c) d)

twinkl.co.uk

5. a)

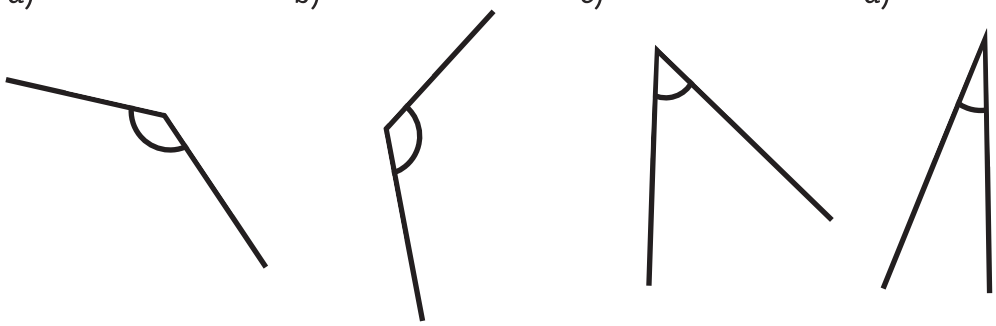

b) c) d)

6. a)

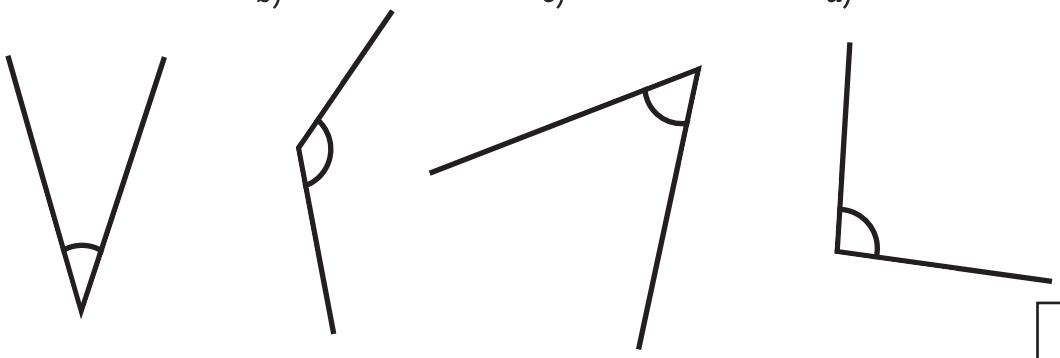

b) c) d)

7. a)

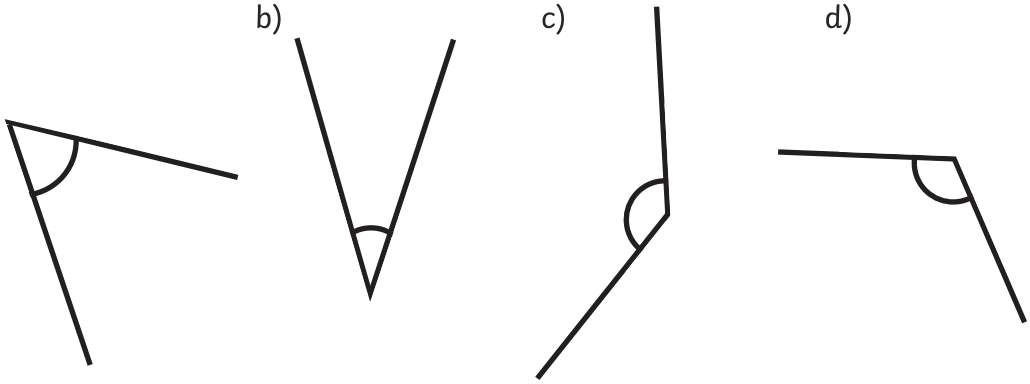

b) c) d)

8. a)

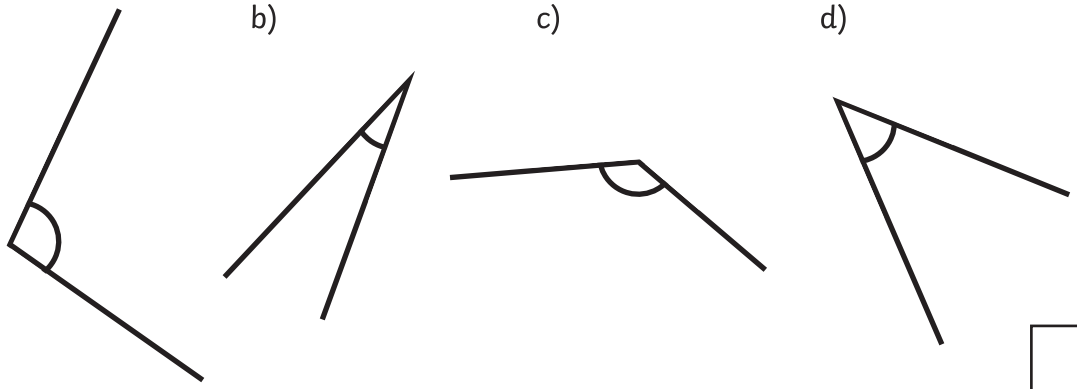

b) c) d)

twinkl.co.uk

9. a)

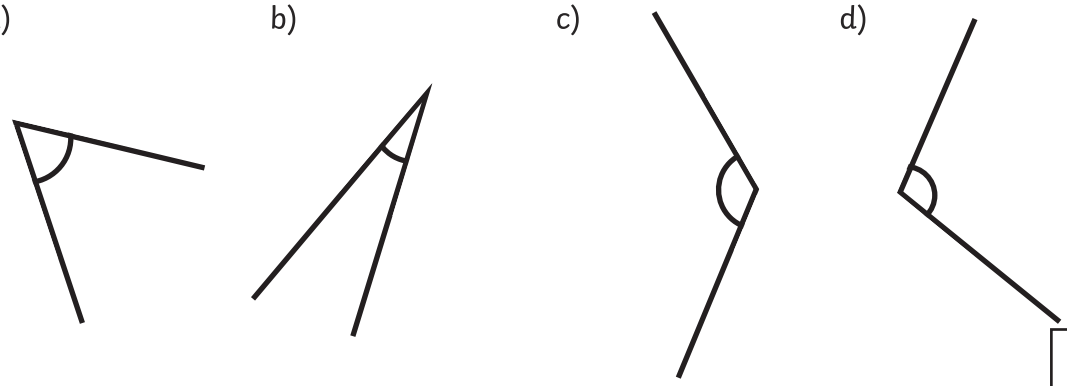

b) c) d)

10. a)

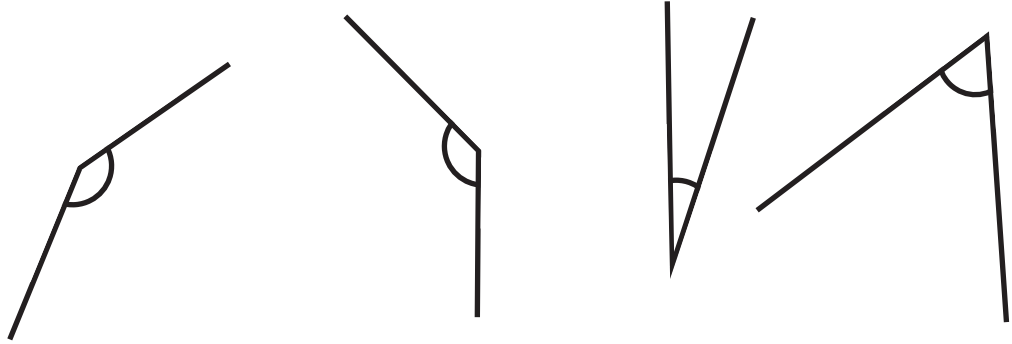

b) c) d)

twinkl.co.uk

Ordering Angles **Answers**

1. | d | b | a | c |
|---|---|---|---|

2. | a | b | d | c |
|---|---|---|---|

3. | d | c | b | a |
|---|---|---|---|

4. | c | a | b | d |
|---|---|---|---|

5. | d | c | b | a |
|---|---|---|---|

6. | a | c | d | b |
|---|---|---|---|

7. | b | a | d | c |
|---|---|---|---|

8. | b | d | a | c |
|---|---|---|---|

9. | b | a | d | c |
|---|---|---|---|

10. | c | d | b | a |
|---|---|---|---|

twinkl.co.uk